Week 8

ANSWER KEYS

Use these answer keys to check your work!

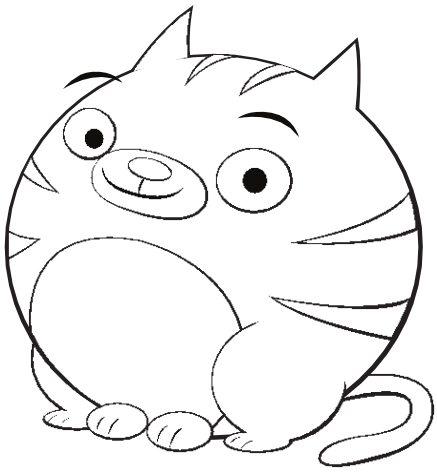

Education.com

Name: _____ Date: _____

Answer Key

Reading Comprehension: Problem and Solution 1

Problem
A conflict between:
- two or more characters
- a character and nature
- a character and herself

*Usually found at the beginning of a story.

Solution
The way in which a problem is solved.

*Usually found at the end of a story.

Directions: Read the passages and complete the chart.

	Problem	Solution
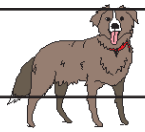 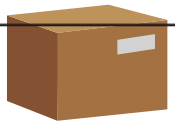 **1. A Package at the Door** On Friday afternoon, the doorbell rang. Ricky ran to the front door to see if his package arrived. He was so excited that he threw open the door. He didn't even think about his dog, Shadow. Shadow darted out the door. He was down the street in a blink of the eye. Luckily, the mailman noticed the dog as it sprinted past him. The mailman chased after Shadow, grabbed his collar, and walked him back to Ricky. Phew, that was close!	**The dog, Shadow, escaped from the house.**	**The mailman chased after the dog and returned him to Ricky's house.**
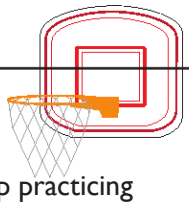 **2. Basketball Practice Blues** Garrett and Jeffrey took turns at the hoop practicing their free throws. Usually Garrett sunk his free throw shots with no trouble, but something was off today. He had not made a single shot. Jeffrey was on fire, though! He made every single free throw shot from the line. Coach McElroy noticed and came to talk to Garrett. "If you adjust your feet," he said, "your shot will go straight." To Garrett's surprise, he made the rest of his free throws!	**Garrett was having trouble making his free throws at basketball practice.**	**Coach McElroy offered Garrett some pointers about his feet that helped him improve his shot.**
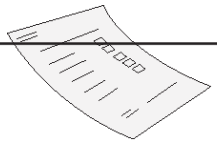 **3. Report Card Time** Maci knew she had earned some good grades and some bad grades. Even though Maci knew her parents would be disappointed, she always followed the rules. She would give them the report card when she got home. When she arrived home, she realized that the report card was not in her binder when she got off the bus. She must have lost it somewhere! Instead of panicking, she made a plan. Maci decided to talk to her teacher about it the next day. Her teacher thanked her for being responsible. She printed Maci a new report card to take home. The teacher even put it in a special envelope.	**Maci lost the report card she was supposed to give to her parents after school.**	**Maci told her teacher the truth and her teacher printed her a new report card to take home to her parents.**

© 2007 - 2020 Education.com

Answers

Synonyms

Synonyms are words with the same or almost the same meaning.

Fill in the circle next to the synonym for the bold word in each sentence below.

1. The dog was **angry** at the strangers.

○ happy ● mad ○ excited ○ depressed

2. We took a **stroll** through the forest trails.

● walk ○ run ○ sleep ○ nap

3. The **wealthy** man had a shiny new car.

○ skip ● rich ○ sad ○ mad

4. I am a very **outgoing** person.

○ joyous ○ run ● friendly ○ angry

5. Mom felt **fortunate** to get a raise at work.

○ skip ○ roll ○ sad ● lucky

6. It was **thoughtful** of Robin to give her last cookie to Margo.

● kind ○ mean ○ angry ○ walk

7. The cat was always **joyful** at meal time.

○ wet ○ upset ● happy ○ angry

8. The diamond necklace was **beautiful**.

● pretty ○ ugly ○ silly ○ dry

9. We felt **miserable** to be inside on a rainy day.

● sad ○ happy ○ friendly ○ run

© 2007 - 2020 Education.com

Math
Fractions

Equal Fractions Answers

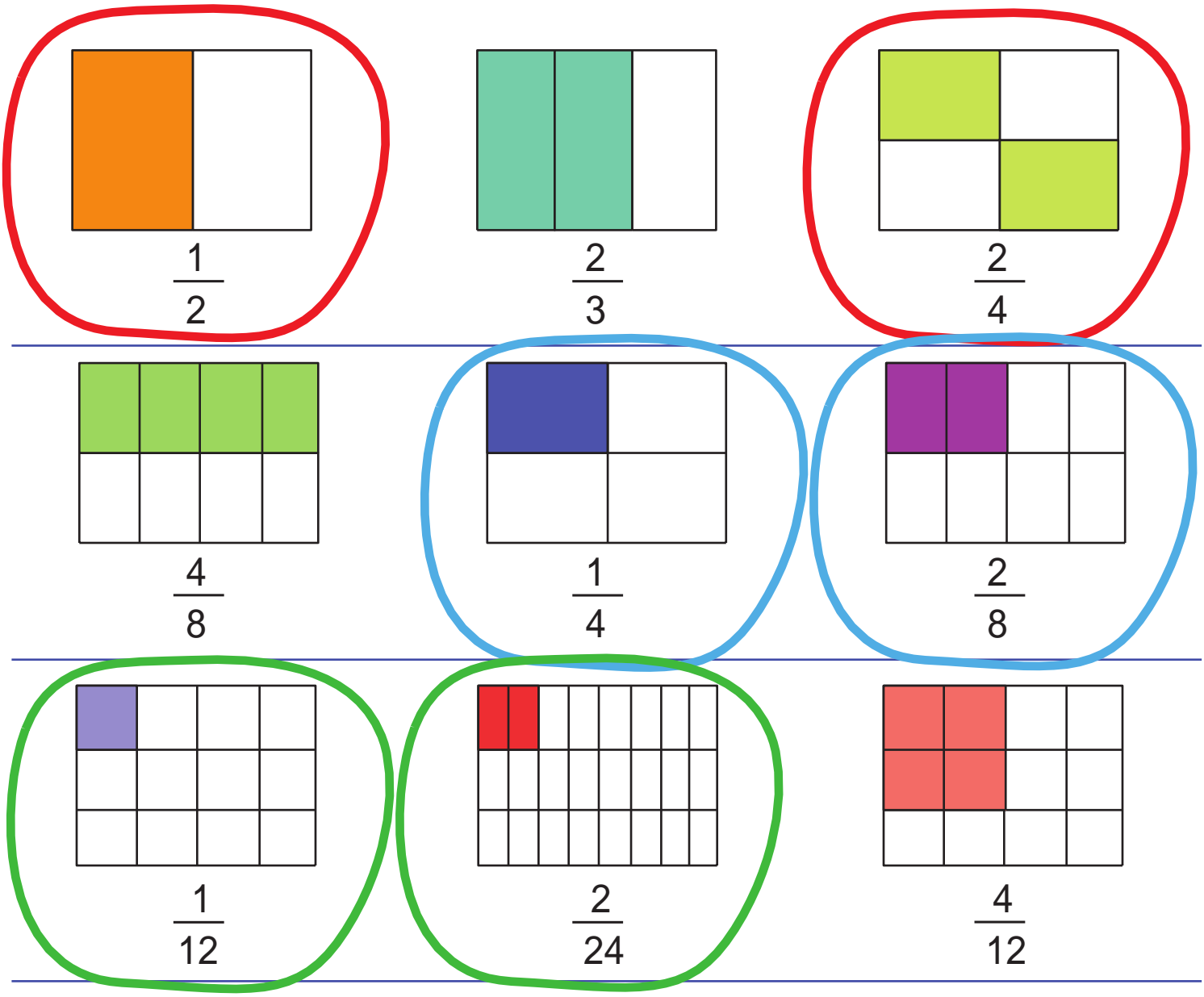

Look at the shaded areas of the pictures below, then circle the ones that are equal.

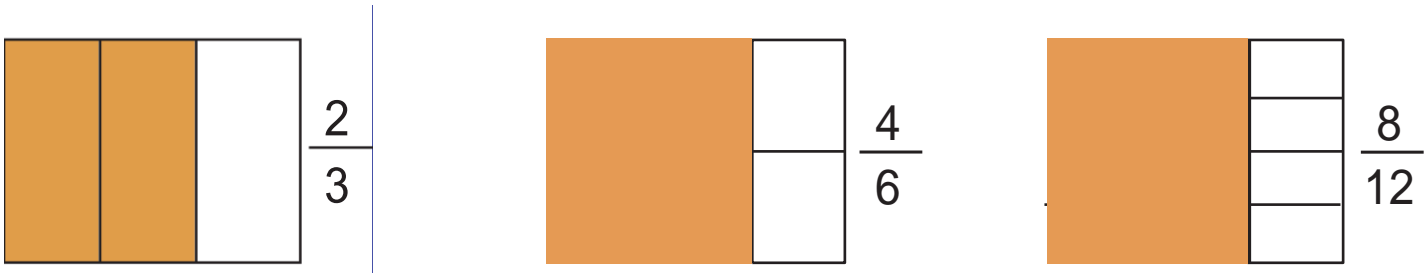

Look at the fraction on the left. Color the boxes on the right so they are each equal to the one on the left.

© 2007 - 2020 Education.com

Name: Date:

AUTHOR'S PURPOSE: Task Cards

ANSWERS

	Author's Purpose	Text Evidence
1	*Persuade*	How do you know? *The author is trying to persuade the reader to get a costume and participate in Halloween.*
2	*Entertain*	How do you know? *The author wrote a story about a girl that the reader can enjoy.*
3	*Persuade*	How do you know? *The author is trying to persuade the reader to watch a dancing show on television.*
4	*Inform*	How do you know? *The author is trying to tell the reader facts about the branches of the military.*
5	*Inform*	How do you know? *The author is trying to teach the reader about various birthday traditions around the world.*
6	*Entertain*	How do you know? *The author wrote a story about two boys and their dad having fun on a road trip.*
7	*Inform*	How do you know? *The author is trying to inform the reader about smoking.*
8	*Persuade*	How do you know? *The author is trying to persuade the reader to buy the house.*

© 2007 - 2020 Education.com

Antonyms Are Cool Answers

Replace each highlighted word with its antonym.

I couldn't stay (asleep) ____awake____during the movie.

The plane will (leave) ____arrive____at four in the afternoon.

I ate my ice cream the (slowest) ____fastest____.

Jessie collected the (least) ____most____seashells.

I am (disappointed) ____happy____we won our first soccer game.

The leopard is a (tame) ____wild____animal.

My dad helped me (break) ____fix____my favorite toy boat.

She is extremely (reckless) ____cautious____when she drives.

Sheila doesn't like to swim in the (shallow) ____deep____end.

This pillow is (hard) ____soft____and fluffy.

I donated my (new) ____old____clothes to charity.

Jamie can't reach the books on the (low) ____high____shelf.

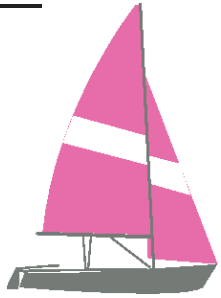

Comparing Fractions

Answers

$\frac{2}{4}$ 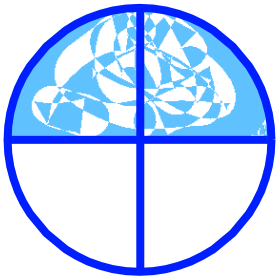 = 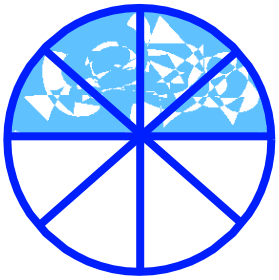 $\frac{4}{8}$

For each problem below, write less than (<), greater than (>), or equal to (=) in the space provided to compare the fractions represented by the shapes.

1) 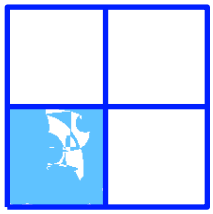 < 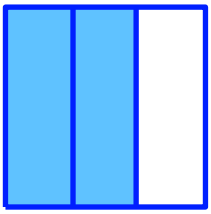

2) 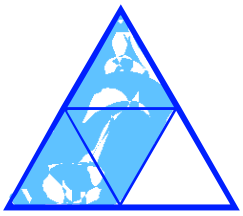 > 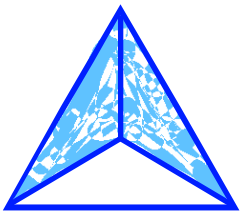

3) 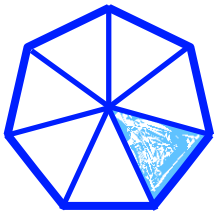 < 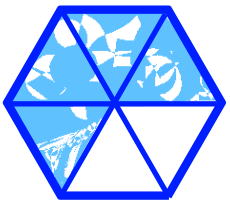

4) 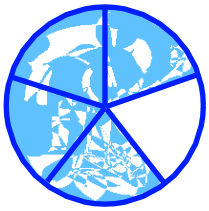 > 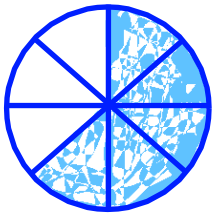

5) 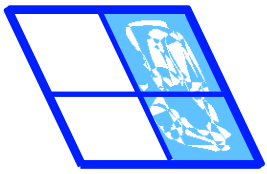 > 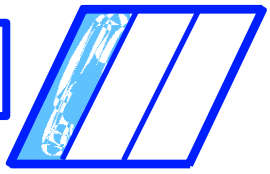

6) 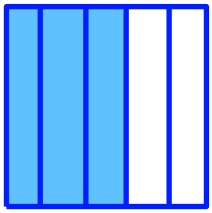 > 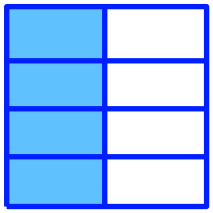

Rewrite the fractions below in order from smallest to largest.

7) $\frac{5}{8}$ $\frac{3}{4}$ $\frac{1}{2}$ $\frac{7}{8}$ $\frac{1}{4}$

$\frac{1}{4}$ $\frac{1}{2}$ $\frac{5}{8}$ $\frac{3}{4}$ $\frac{7}{8}$

Name: _____ Date: _____

Answer Key

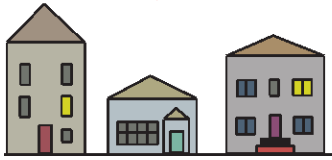

Comparing Two Nonfiction Texts: A Female Freedom Fighter

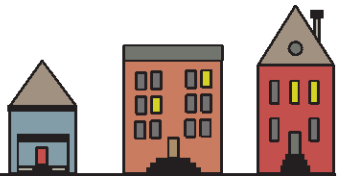

Student answers may vary:

		Similarities	
Topic What topic is being explored in these two texts? How are the topics dierent?	e text includes dates of the events in her life.	Harriet Tubman	is text gives more explanation about her life.
Main Idea What is the main idea or main focus of each of the texts?		Harriet Tubman was an important gure in the eort to get slaves to freedom.	
Supporting Details List at least two details that the texts have in common. List at least two details that are dierent in the texts.	-Harriet Tubman is the most famous conductor from the Underground Railroad. -She escaped in 1849.	-Harriet Tubman escaped slavery and reached Pennsylvania. -She then decided to go back and help others.	-Harriet Tubman ran away when she heard about being sold. -Harriet Tubman worked for the Union Army.
Written Response: Which text would be better to nd information about Harriet Tubman's escape? How do you know?	Text 2 would be better to nd information about Harriet Tubman's escape. It gives more detailed information about her escape. While it does not give the exact year, it explains Harriet Tubman's escape by including information about where and when she traveled. It also explains how she remained safe during the escape.		

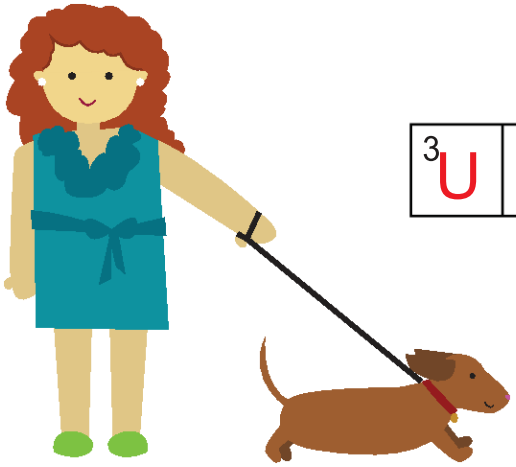

						1 N					
						A		2 H			
3 U	N	D	E	R				4 E	A	S	Y
						R		A			
				5 D		O		V			
				6 A	L	W	A	Y	S		
				N							
	7 W			G							
8 R	E	M	9 E	M	B	E	R		10 B	E	S	T
	A		A			R			R		
	L		R		11 M	O	R	N	I	N	G
	T		L			U			G		
	H		Y			S			H		
	Y								T		

Education.com

Find worksheets, games, lessons & more at education.com/resources

© 2007 - 2020 Education.com

COLOR BY NUMBER Answers

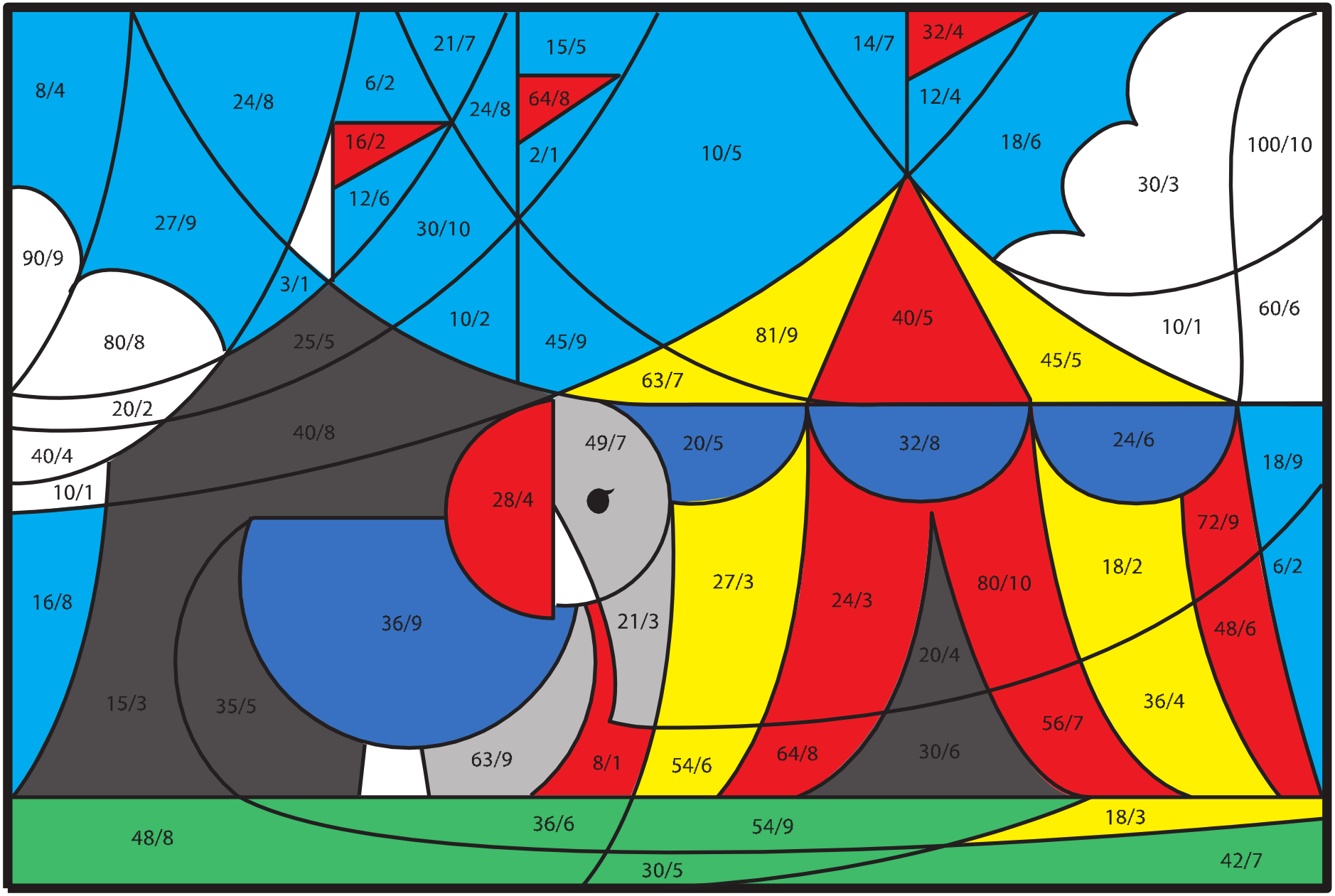

Solve the following division problems. Color based on the answers matching to the color key.

SKY BLUE : 2 and 3 BLUE : 4 BLACK : 5 GREEN : 6 GRAY: 7 RED : 8 YELLOW : 9 WHITE: 10

Find worksheets, games, lessons & more at education.com/resources
Education.com Copyright © 2012-2013 by Education.com
More worksheets at www.education.com/worksheets
© 2007 - 2020 Education.com

Name _____ Answers Date _____

Reading Comprehension
The Man, the Boy, and the Donkey

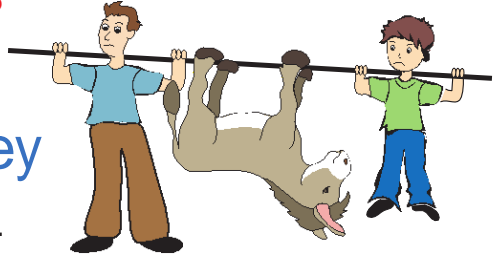

Directions: Read the fable and answer the questions that follow.

Once, a man and his son were going to the market with their donkey. As they walked a man passed them and said, "How silly. You are walking that donkey when you could be riding it instead. What is a donkey for but to ride on?"

Hearing this, the man put his boy on the donkey's back and they went on their way. But soon they passed a group of women, one of whom said: "You should be ashamed of yourself young man. Your father who is older than you should be riding and you should be walking." Red-faced and embarrassed the boy jumped down to have his father get up on the donkey.

They hadn't gone far when they passed a man and a woman, one of whom said to the other: "Doesn't he know they can both t on that donkey? His boy doesn't have to walk this dusty road."

Well, the man didn't know what to do, but at last he took his son up and sat him down in front of him on the donkey. They reached the town and people began to jeer and point at them. "You're overloading that poor donkey -- you and your son both sitting there. You both look strong! You'd be better o carrying the donkey yourselves."

They got o of the donkey and tried to think what to do. At last they cut down a pole and tied the donkey's feet to it. With it tied to the pole like this they raised the pole to their shoulders and carried the donkey towards the bridge that lead to the market. This was dicult to do.

The townspeople laughed and heckled them so much that the donkey was frightened by everything going on. Its feet slipped loose from the ropes and it fell. Once it got to its feet again it ran away kicking and bucking.

"That will teach you," said an old man who had followed them. "Try to please everyone and you will please no one."

1. Where were the man and the boy traveling?

The man and the boy were traveling to the market.

2. Why did the man put the boy on the donkey?

The man put the boy on the donkey because a man told him that he could be riding on the donkey instead of walking it.

3. What happened after they passed a man and woman?

After they passed the man and woman, the man brought the boy up onto the donkey with him so they could both ride.

4. How did the people act when the man and the boy reached the town?

When the man and the boy reached the town, the people laughed at them and pointed.

5. What does the picture show?

The picture shows how the man and the boy carried the donkey.

© 2007 - 2020 Education.com

Antonyms in the Sky Answers

Game Page

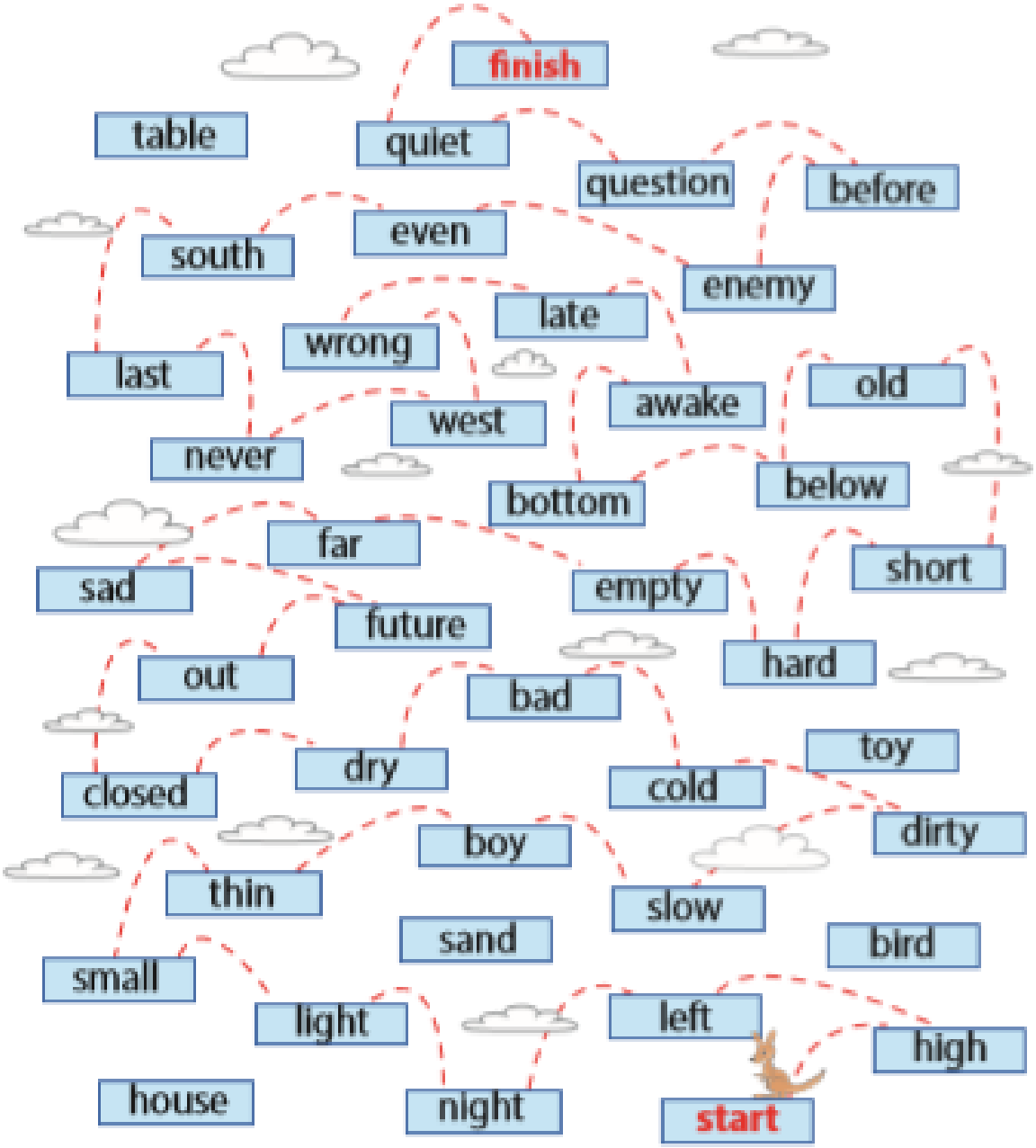

The object of this game is to help Drew the kangaroo jump from board to board to reach the top.
To find the correct path, use the clues on the following page.

Picnicking Signs Answers

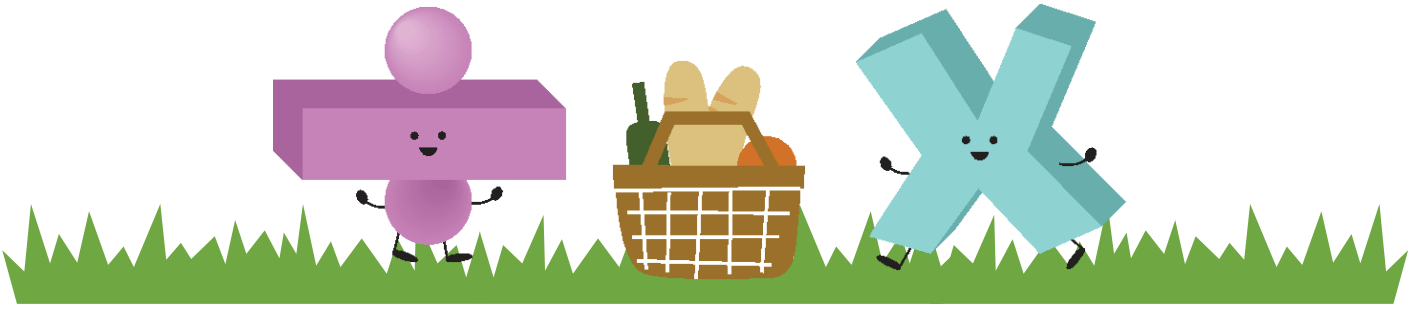

The multiplication and division signs are having a picnic. While they're gone, it's up to you to fill in the missing multiplication or division sign in each equation.

8 x 2 = 16	7 x 9 = 63	40 ÷ 8 = 5
3 x 7 = 21	64 ÷ 8 = 8	56 ÷ 7 = 8
24 ÷ 4 = 6	36 ÷ 4 = 9	30 ÷ 5 = 6
4 x 4 = 16	4 x 5 = 20	6 x 3 = 18
54 ÷ 6 = 9	21 ÷ 7 = 3	5 x 6 = 30
12 ÷ 3 = 4	2 x 9 = 18	49 ÷ 7 = 7
9 x 3 = 27	8 x 4 = 32	2 x 6 = 12

© 2007 - 2020 Education.com

Name: _____ Date: _____

Answer Key

Reading Comprehension: Sugar and Spice

Directions: Read the story below. en answer the questions.

Sugar and Spice

It was Saturday, and Mindy was getting ready for her birthday party. In just three hours, all of her friends would arrive with presents and excitement. Every year, Mindy and her mom made a cinnamon cake fresh on the day of her birthday party, and Mindy thought this year would be no dierent. Excited, she waited for her mom in the kitchen.

Mindy's mother came into the kitchen and took her apron from a hook on the wall. Instead of putting it on, she lifted it over Mindy's head. Surprised, Mindy stood as her mom tied the strings of the apron behind her.

"Mindy, I think you're old enough to mix the batter yourself this year. I'm sure you can do it. Remember what we say?"

"Yes… Baking is just a little sugar and a little spice."

"at's right," said Mindy's mom. "Now, go ahead and start. I'm going to go blow up the balloons." With that, she left Mindy alone in the kitchen.

Maybe her mom was right. Maybe there wasn't much to it. Carefully, Mindy measured out the ingredients and poured them into a big bowl. en, she cautiously mixed the batter until it was perfectly smooth. Carefully, she poured the batter into the cake pan. en she called to her mom.

"It's ready to go into the oven," Mindy said. Her mom turned on the oven, set the temperature, and popped the pan into the oven. Mindy had actually done it!

When the cake came out, something seemed wrong. Mindy tried to poke it with a toothpick, just as her mother always did. e toothpick wouldn't go through. e cake was almost as hard as a rock!

"I did exactly what I was supposed to," Mindy moaned. "I was so careful! I didn't put the eggs in until last, and I measured the baking soda exactly."

"Baking *soda*? Oh, dear. at's the problem. You were supposed to use baking *powder*."

Mindy began to cry. "I'm sorry, mom. I tried so hard."

Mindy's mom gave her a big hug. "I'm the one who's sorry. I expected too much and I was hard on you. I guess you could say I used too little sugar and too much spice!"

Mindy laughed, and her mom laughed, too.

"Now, let's try again," said Mindy's mom. "is time, we'll do it together."

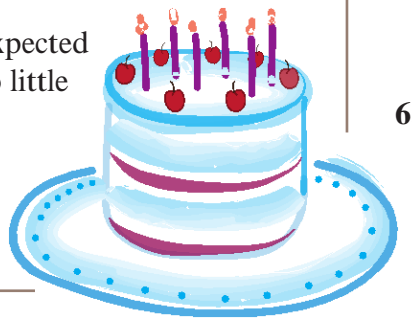

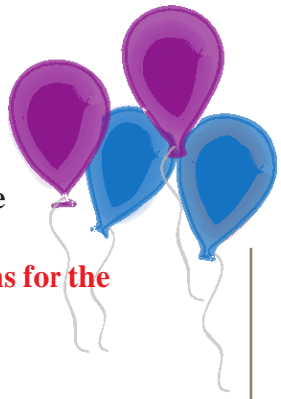

1. Who blew up the balloons for the birthday party?

Mindy's mom blew up the balloons for the birthday party.

2. What mistake did Mindy make while baking the cinnamon cake on her own?

Mindy's mistake was that she used baking soda instead of baking powder while making the cake.

3. When did Mindy and her mom make a cinnamon cake each year?

Mindy and her mom make a cinnamon cake each year on the day of Mindy's birthday party.

4. Where did Mindy wait for her mom?

Mindy waited for her mom in the kitchen.

5. Why was the cake almost as hard as a rock? e cake was almost as hard as a rock because Mindy used a wrong ingredient.

6. How did Mindy and her mom prepare for the birthday party?

Mindy and her mom prepare by making a cake and setting up balloons for the birthday party.

Same and Opposite

Answers

Write a synonym and an antonym for each word. Use the words from the word box.

laugh	false	dicult	moist
ill	dierent	healthy	full
easy	cowardly	sob	factual
similar	dry	famished	daring
construct	rich	destroy	poor

	SYNONYM	ANTONYM
true	factual	false
damp	moist	dry
cry	sob	laugh
alike	similar	different
build	construct	destroy
hard	difficult	easy
sick	ill	healthy
wealthy	rich	poor
hungry	famished	full
brave	daring	cowardly

A Matter of Time Answers

Answer the questions about time.

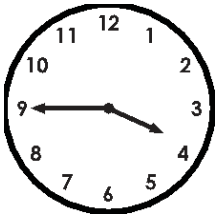

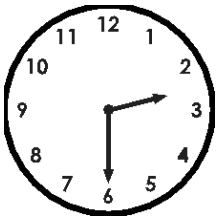

Janey went to the library at 3:45 p.m. and left at 7:45 p.m. How long was she at the library?

four hours

Nikki went to a concert that started at 2:30 p.m. It ended at 4:00 p.m. How long was the concert?

one and a half hours

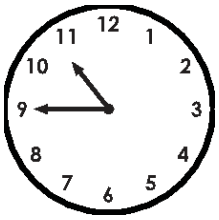

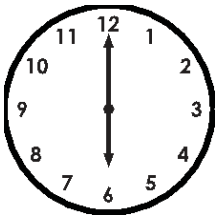

Joji went to the park at 10:45 a.m. and left at 12:00 p.m. How long was he at the park?

one hour and 15 minutes

Mike went to see a movie at the theater that was 1 hour and 45 minutes long. It started 6:00 p.m. What time did it end?

7:45 p.m.

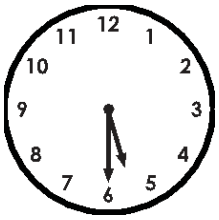

It started snowing outside at 5:30 p.m. It stopped snowing at 6:45 p.m. How long did it snow?

one hour and 15 minutes

© 2007 - 2020 Education.com

Answers

ARE YOU A LEADER?

Decipher this famous quote about leadership using the secret code below

I	F		Y	O	U	R		A	C	T	I	O	N	S
16	10		8	3	7	5		2	19	12	16	3	9	13

I	N	S	P	I	R	E		O	T	H	E	R	S
16	9	13	4	16	5	6		3	12	11	6	5	13

T	O		D	R	E	A	M		M	O	R	E	,
12	3		14	5	6	2	15		15	3	5	6	

L	E	A	R	N		M	O	R	E	,		D	O
17	6	2	5	9		15	3	5	6			14	3

M	O	R	E		A	N	D		B	E	C	O	M	E
15	3	5	6		2	9	14		18	6	19	3	15	6

M	O	R	E	,		Y	O	U		A	R	E		A
15	3	5	6			8	3	7		2	5	6		2

L	E	A	D	E	R	.
17	6	2	14	6	5	

- John Quincy Adams
(6th president of the United States)

1	2	3	4	5	6	7	8	9	10	11	12	13	14	15	16	17	18	19	20
J	A	O	P	R	E	U	Y	N	F	H	T	S	D	M	I	L	B	C	G

Name: _____ Date: _____

Alphabet Symmetry

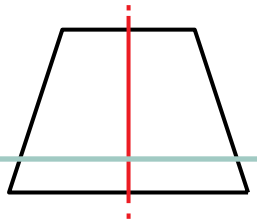

A shape has symmetry when two sides look the same. A shape is symmetrical if it can be folded in half and the two sides are mirror images of each other.

A line of symmetry is a line that separates the shape into two parts that are the same shape and size.

Directions: *Determine if each letter has a line of symmetry. If it has a line of symmetry, draw it and write Yes on the line. If it does not have a line of symmetry, write No on the line. An example is shown below.*

Example: A Symmetry? Yes

1. B Symmetry? Yes	2. C Symmetry? Yes	3. D Symmetry? Yes	4. E Symmetry? Yes	5. F Symmetry? No
6. G Symmetry? No	7. H Symmetry? Yes	8. I Symmetry? Yes	9. J Symmetry? No	10. K Symmetry? No
11. L Symmetry? No	12. M Symmetry? Yes	13. N Symmetry? No	14. O Symmetry? Yes	15. P Symmetry? No
16. Q Symmetry? No	17. R Symmetry? No	18. S Symmetry? No	19. T Symmetry? Yes	20. U Symmetry? Yes
21. V Symmetry? Yes	22. W Symmetry? Yes	23. X Symmetry? Yes	24. Y Symmetry? Yes	25. Z Symmetry? No

Name Answer Key **Date**

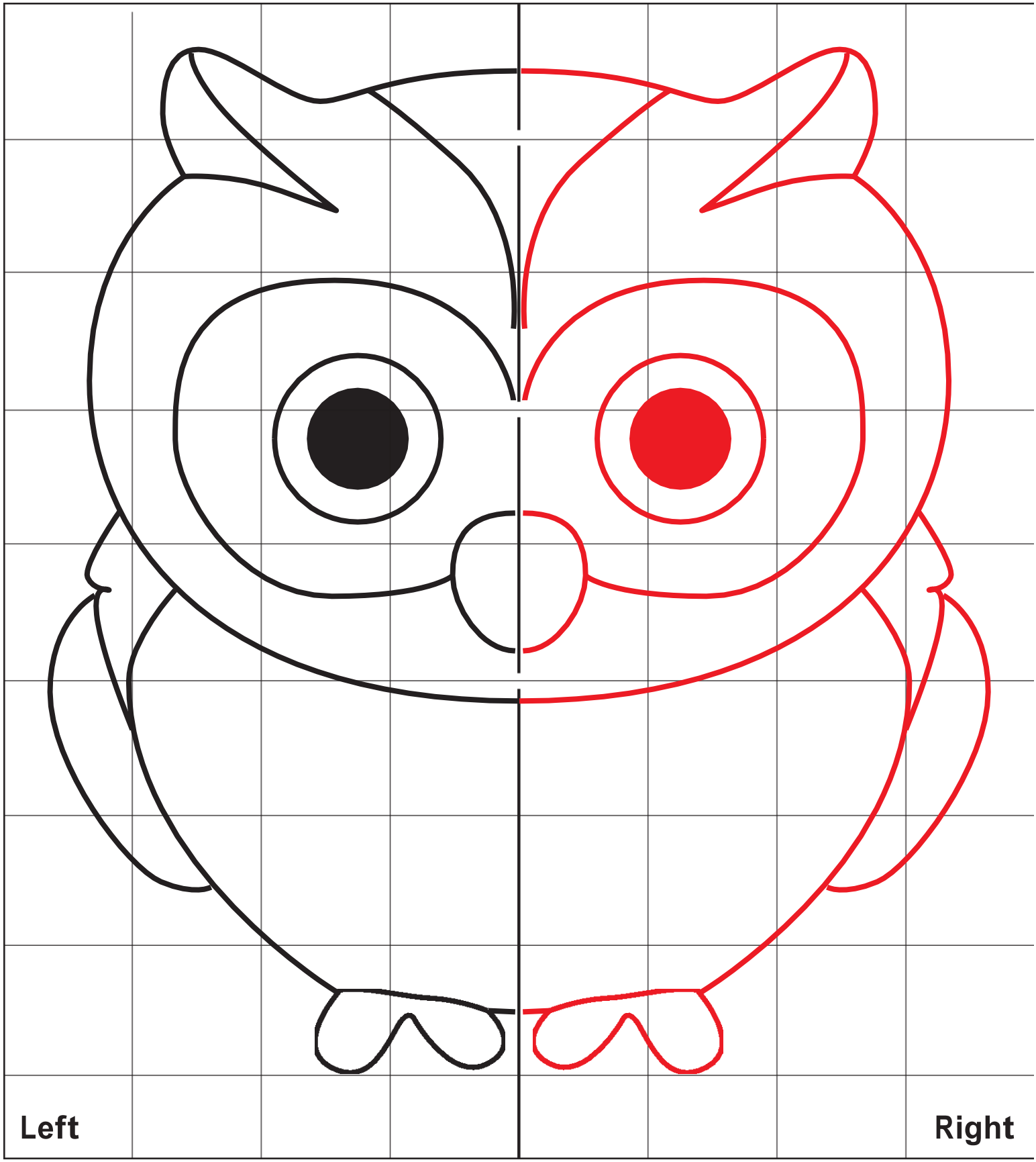

Practice in Symmetry: Use the grid below to draw a *mirror-image* of the owl's left side on the blank side of the axis.

Axis

© 2007 - 2020 Education.com

Answers

Spelling Swerves #4

Find as many four-letter words as you can in the puzzles. To find the words, follow the letters up, down, horizontal or diagonal. **(Answers)**

___ROSE___
___DIAL___
___SOUR___
___CROP___
___SLOP___
___LOSE___
___COOL___
___SOON___
___DUES___
___DOSE___
___CORD___
___RUSH___
___COOP___
___DISH___
___NOSE___
___POSE___

Y	R	A	N
C	I	O	L
D	O	S	P
R	U	E	H

PATH
SHOE
MORE
LORE
PAST
DATE
TAPS
RACK
PLEA
ROLE
RACE

MOLE
SEAT
HEAT
PADS
SPAT

CARE
DASH
HOLE
HEAP
TEAR
EAST
EATS
LEST
REST
SEAR

D	A	E	H
P	S	T	K
H	L	E	C
M	O	R	A

FIND
KIND
HIND
BOAT
BORE
BONE
MAKE
TAKE
RAKE

HIKE
TANK
RANK

ROBE
REAM
MARE
KNOB
DART
BEAR
NEAR
FINE
BOAR

E	F	I	H
I	K	N	D
N	O	A	T
B	E	R	M