Name : _____ Score : _____

Teacher : _____ Date : _____

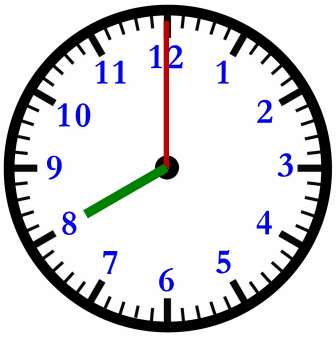

Clock A

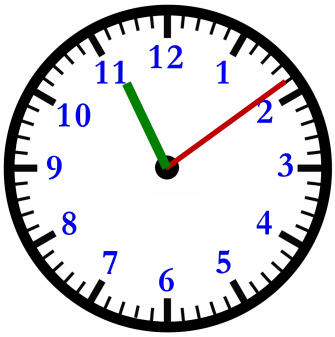

Clock B

What time is on Clock A ? _____

What time is on Clock B ? _____

How much time has elapsed between Clock A and B ? _____

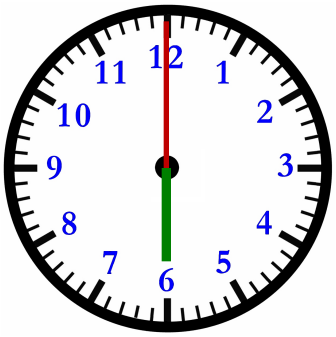

Clock A

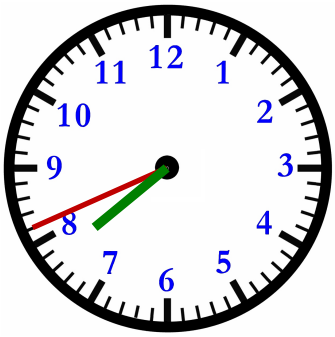

Clock B

What time is on Clock A ? _____

What time is on Clock B ? _____

How much time has elapsed between Clock A and B ? _____

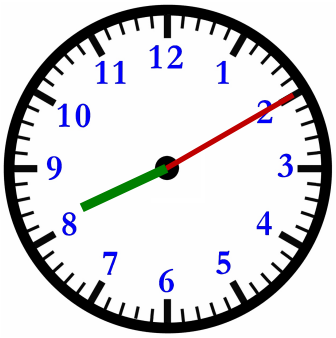

Clock A

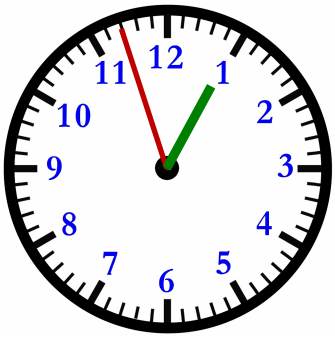

Clock B

What time is on Clock A ? _____

What time is on Clock B ? _____

How much time has elapsed between Clock A and B ? _____

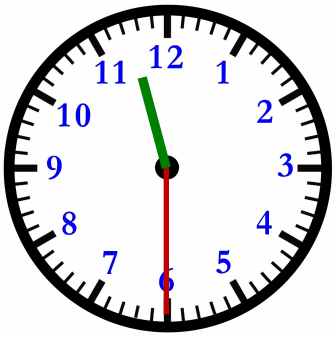

Clock A

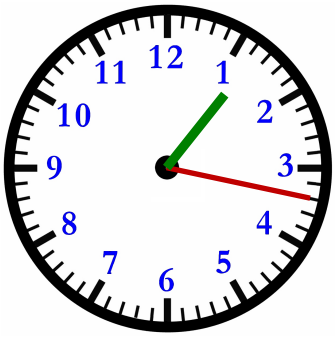

Clock B

What time is on Clock A ? _____

What time is on Clock B ? _____

How much time has elapsed between Clock A and B ? _____

Math-Aids.Com

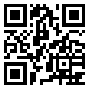

Name : _____ Score : _____

Teacher : _____ Date : _____

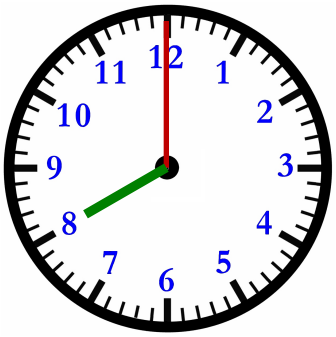

Clock A

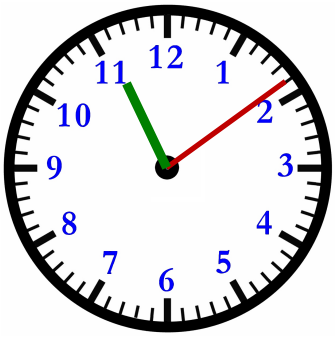

Clock B

What time is on Clock A ? 8:00

What time is on Clock B ? 11:09

How much time has elapsed between Clock A and B ? 3 hrs and 9 mins

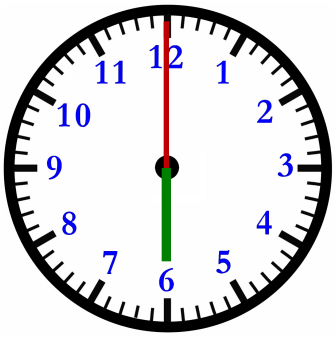

Clock A

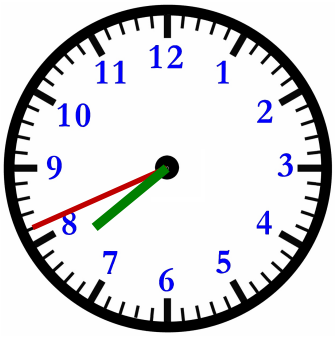

Clock B

What time is on Clock A ? 6:00

What time is on Clock B ? 7:41

How much time has elapsed between Clock A and B ? 1 hrs and 41 mins

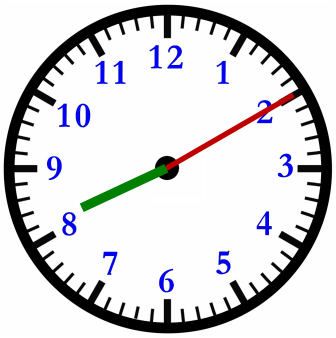

Clock A

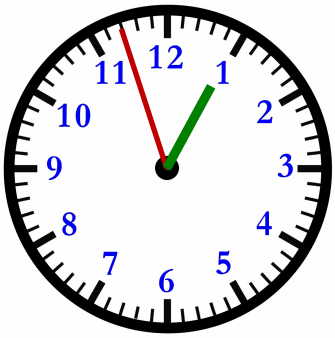

Clock B

What time is on Clock A ? 8:10

What time is on Clock B ? 12:57

How much time has elapsed between Clock A and B ? 4 hrs and 47 mins

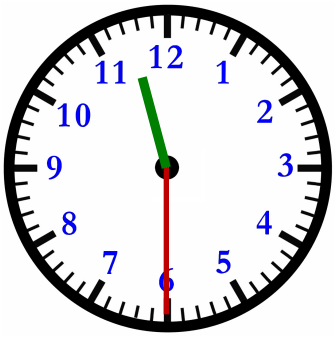

Clock A

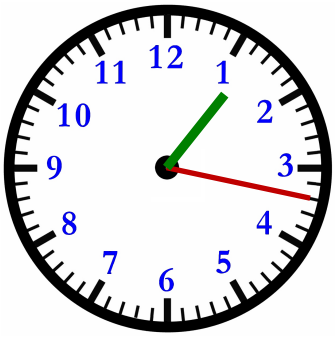

Clock B

What time is on Clock A ? 11:30

What time is on Clock B ? 1:17

How much time has elapsed between Clock A and B ? 1 hrs and 47 mins

Math-Aids.Com