Perimeter of rectangles

Grade 3 Geometry Worksheet

Find the perimeter of each rectangle.

1. 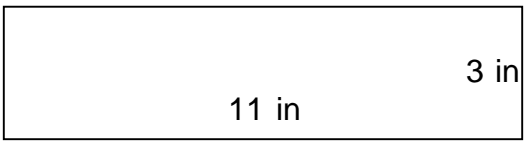

2. 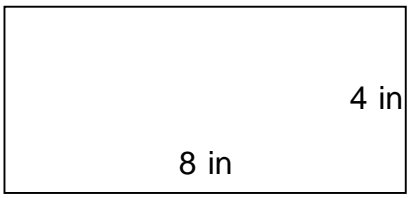

3. 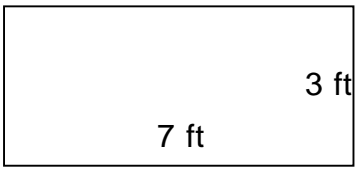

4. 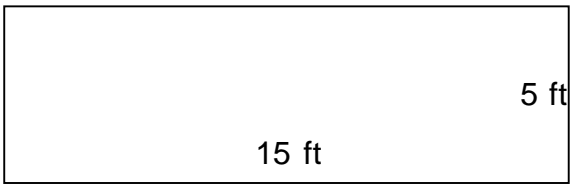

5. 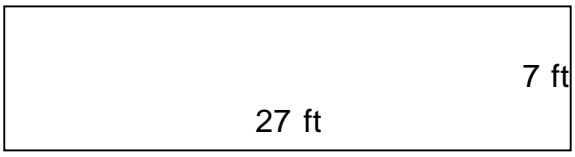

6. 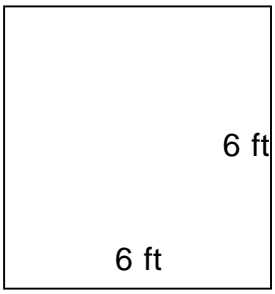

7. 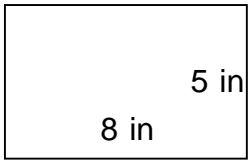

8. 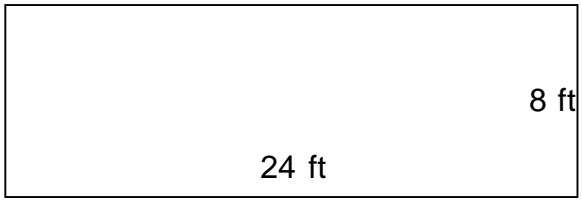

© www.k5learning.com

Perimeter of rectangles

Grade 3 Geometry Worksheet

Find the perimeter of each rectangle.

1.

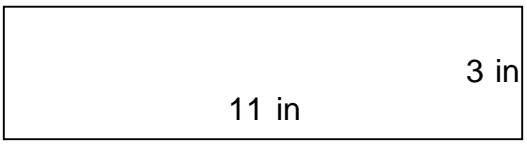

P = 28 in

2.

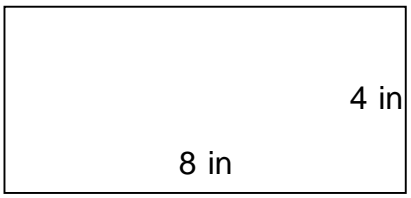

P = 24 in

3.

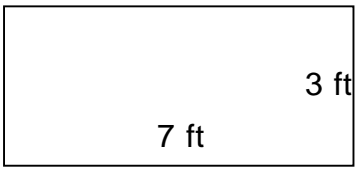

P = 20 ft

4.

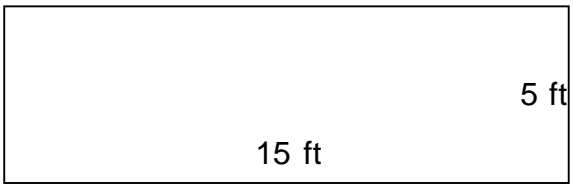

P = 40 ft

5.

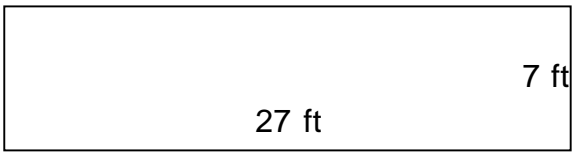

P = 68 ft

6.

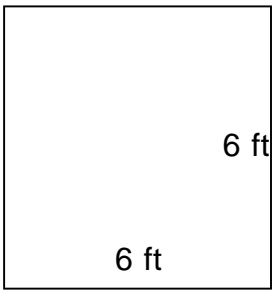

P = 24 ft

7.

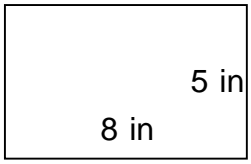

P = 26 in

8.

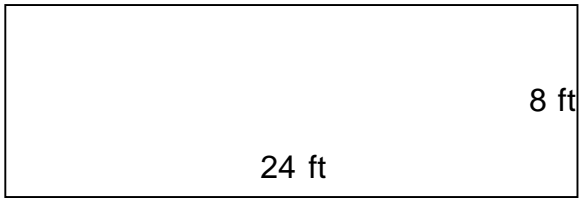

P = 64 ft

© www.k5learning.com