

Name : _____

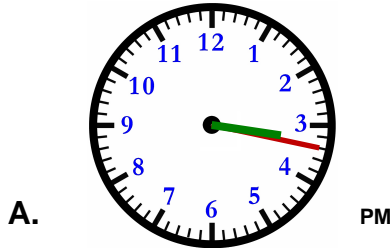
Score : _____


Teacher : _____


Date : _____


Matching Digital and Analog Clocks

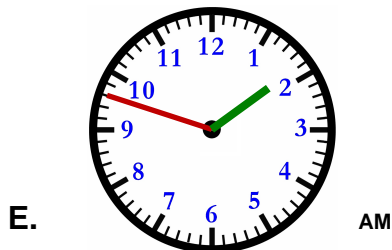
Match the letter of each analog clock to a digital clock based on the time shown.













Name : _____

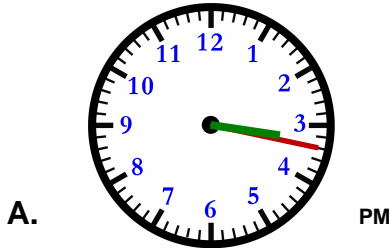
Score : _____

Teacher : _____


Date : _____

Matching Digital and Analog Clocks


Match the letter of each analog clock to a digital clock based on the time shown.



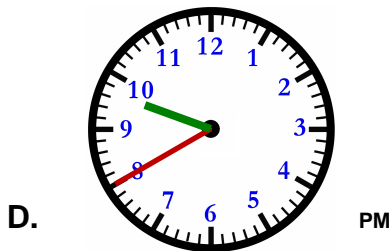
 A.



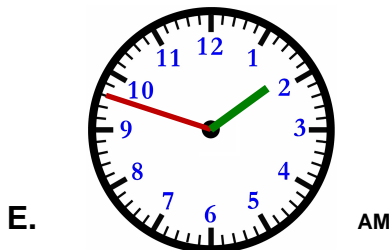
 B.



 D.



 E.



 C.

